TARTMA

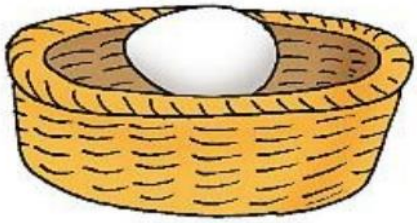

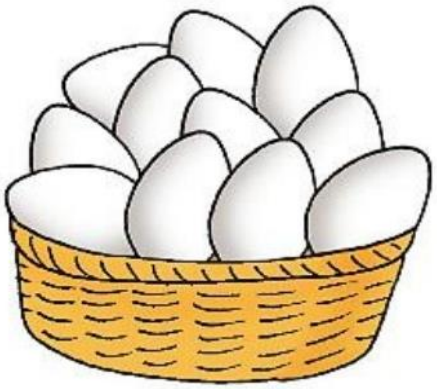

- Nesneleri inceleyiniz.

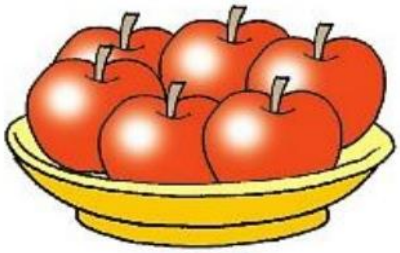

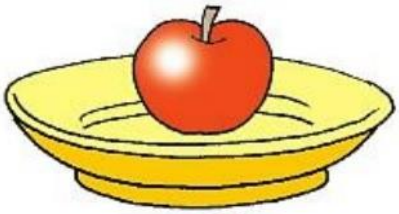

- Hangi sepet daha ağırdır?

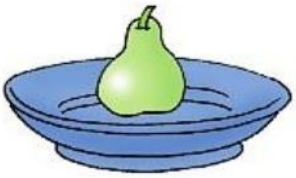

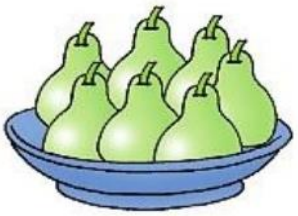

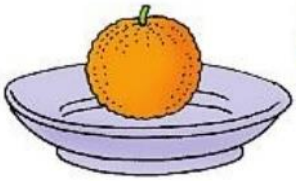

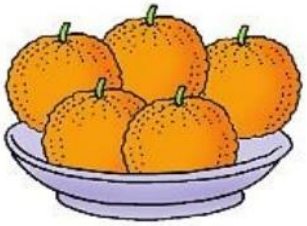

- Hangi tabak daha hafiftir?

- Hafif olanları çarpı işareti (X) ile işaretleyiniz.

HANGİSİ EN HAFİF?

Nesneleri inceleyiniz. En hafif olanları işaretleyiniz.

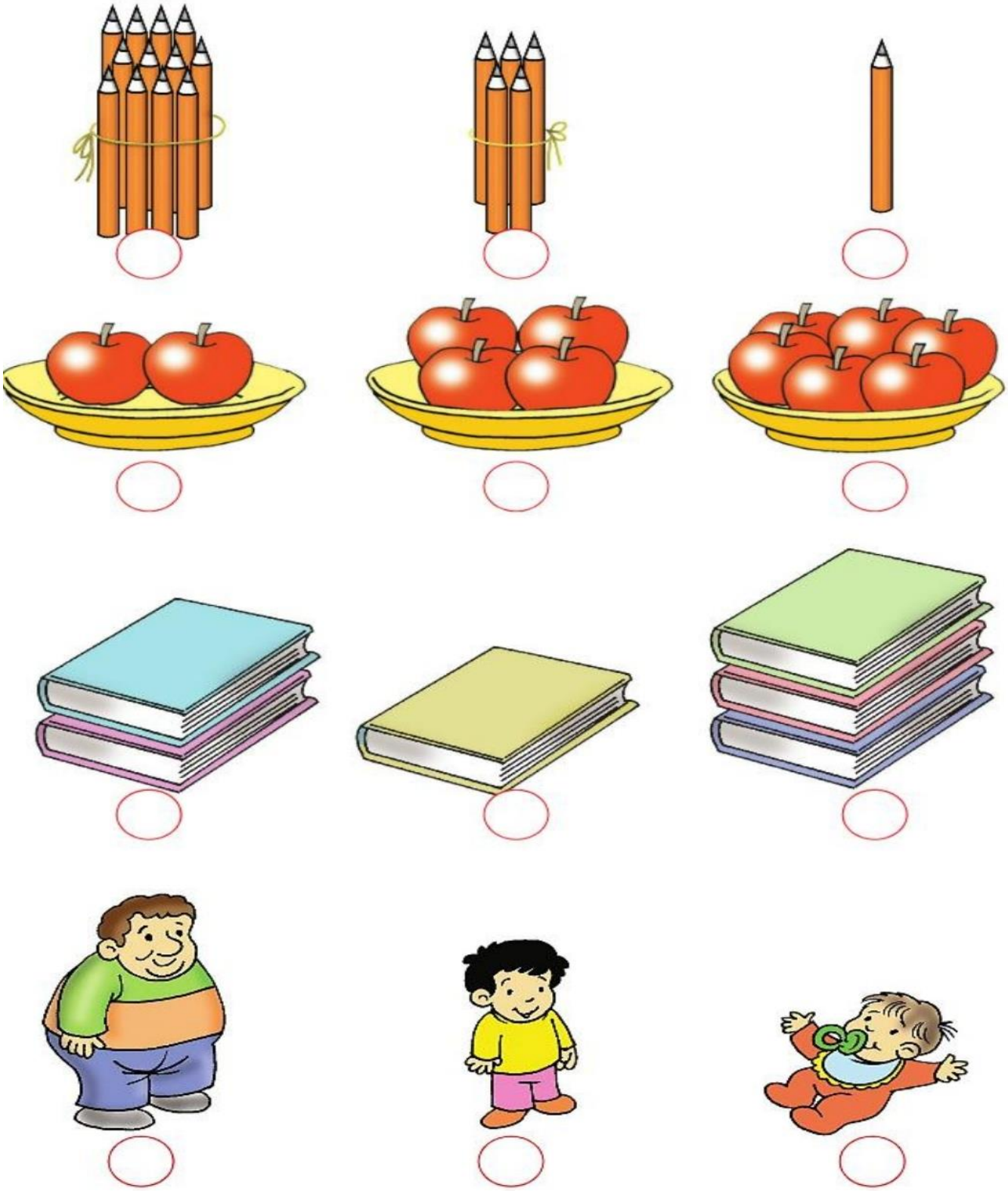

■ Nesneleri inceleyiniz. En ağır olanları işaretleyiniz.

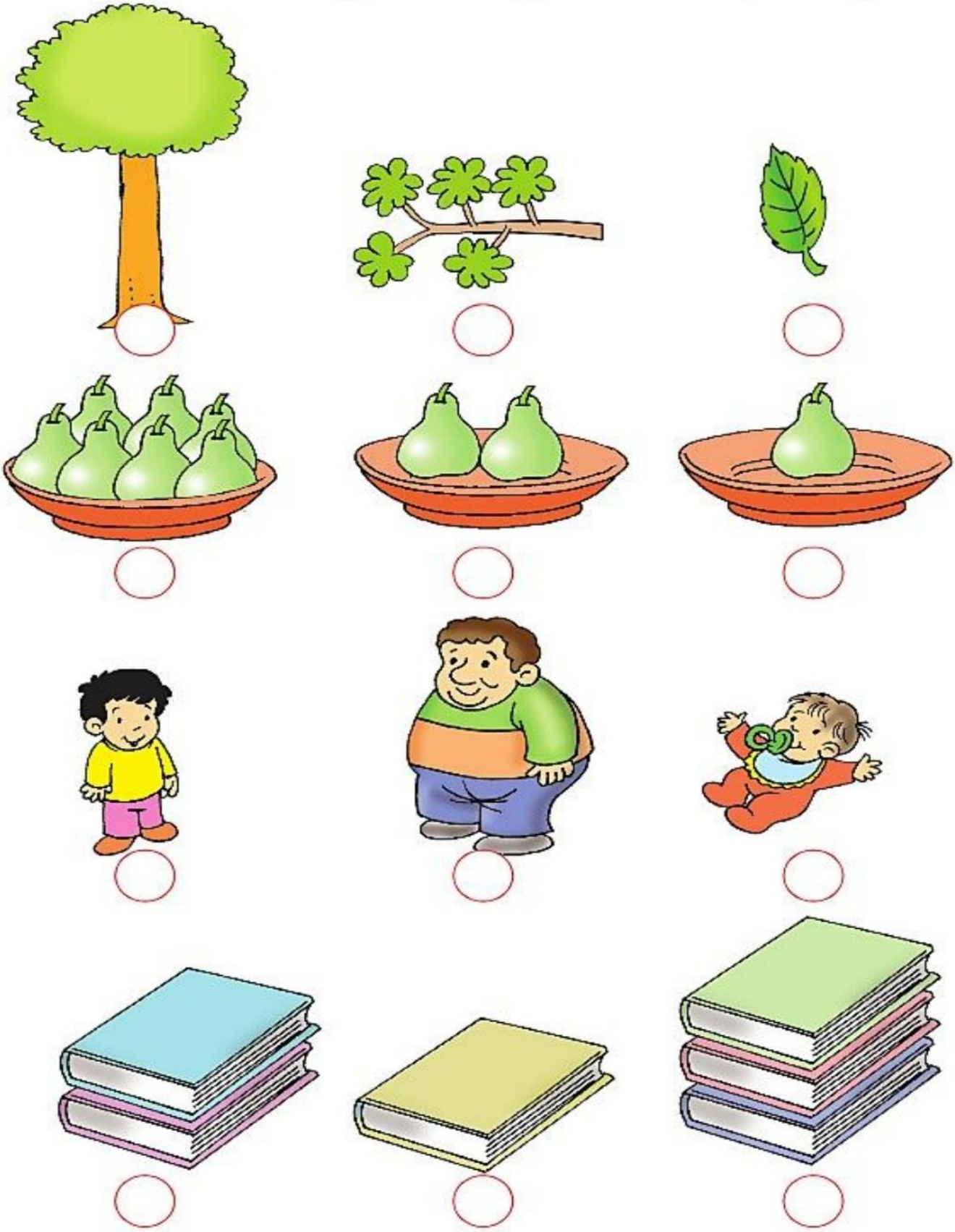

Hafif olan hayvanları işaretleyiniz.

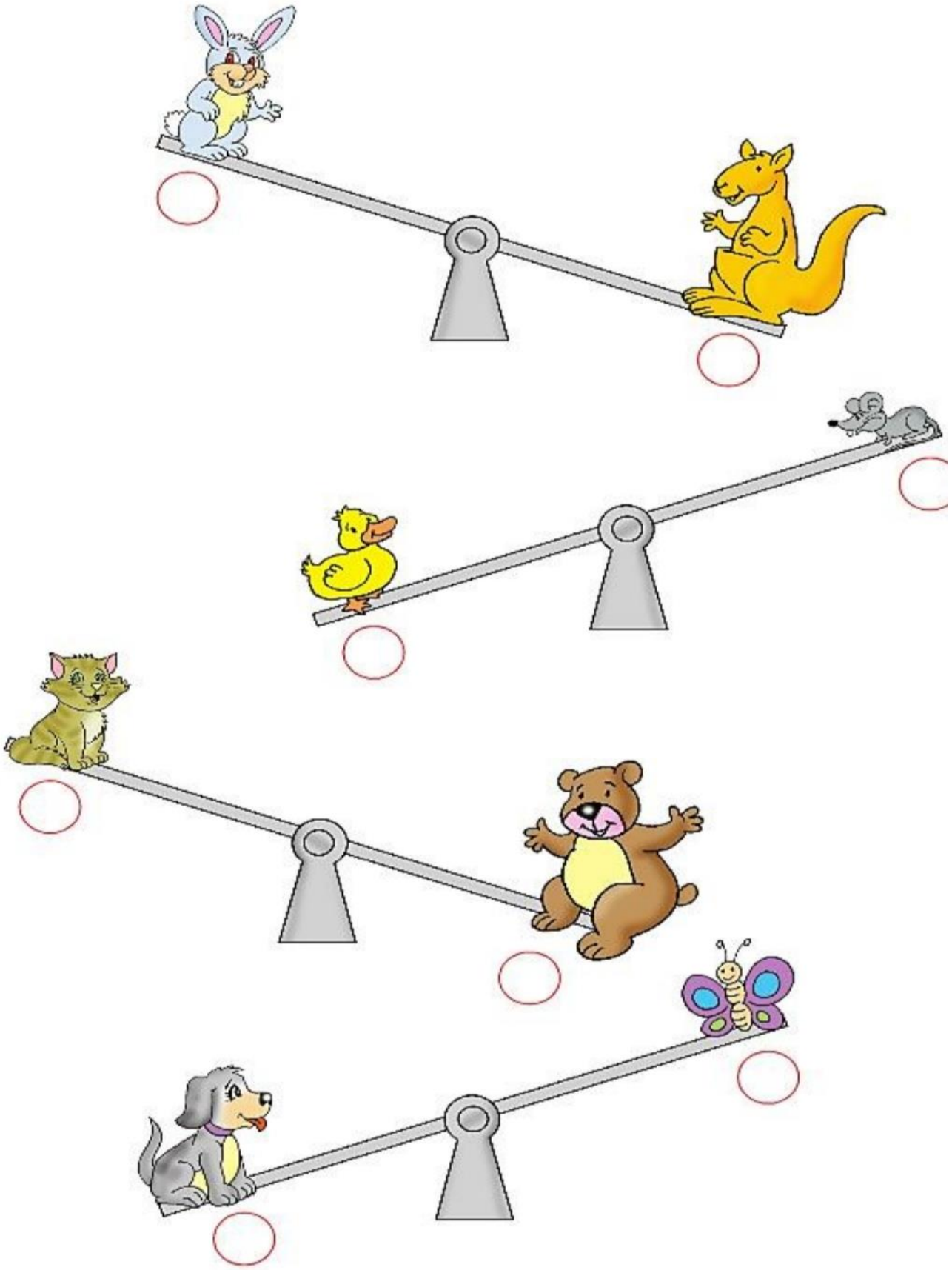