Besondere Dreiecke

_____ -Dreieck	_____ -Dreieck	_____ -Dreieck
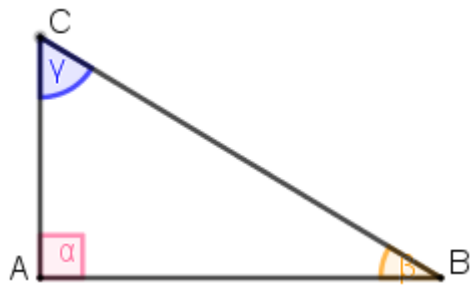	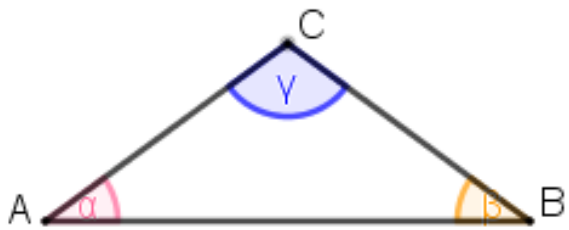	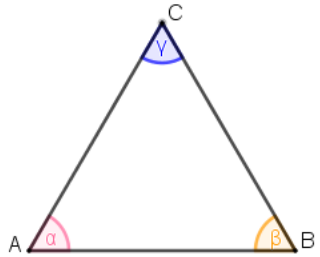

Winkelsummen

Dreieck	Viereck
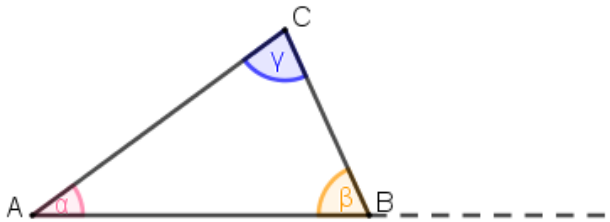	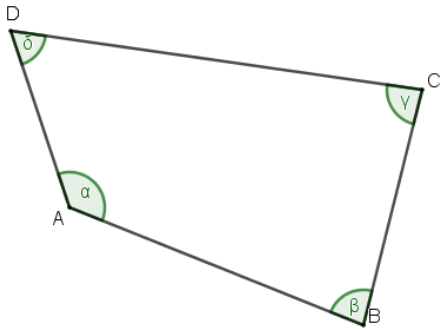
Die Winkelsumme im Dreieck beträgt	Die Winkelsumme im Viereck beträgt