農圃道官立小學
預習工作紙
數學（探究圖形周界與平面圖形的關係）

姓名：_____（　　）　　成績：_____

班別：四年級（　　）班　　日期：_____

試繪出周界是12厘米的矩形。

除了以上的矩形外，還有哪些平面圖的周界是 12 厘米呢？

農圃道官立小學
工作紙
數學

姓名：_____（　　）　　成績：_____

班別：四年級（　　）班　　日期：_____

學習重點：探究圖形周界與平面圖形的關係

試繪出周界是16厘米的平面圖。

農圃道官立小學
課堂筆記
數學

姓名：_____（　　）

班別：四年級（　　）班　　日期：_____

1. 周界相同，最大的都是甚麼圖形？

_____

2. 周界一樣的矩形，最大的一個有什麼特別？

_____

_____

2. 這一堂課中，我學會了：

_____

_____

_____

_____

_____

_____

_____

_____

1,2 號錦囊

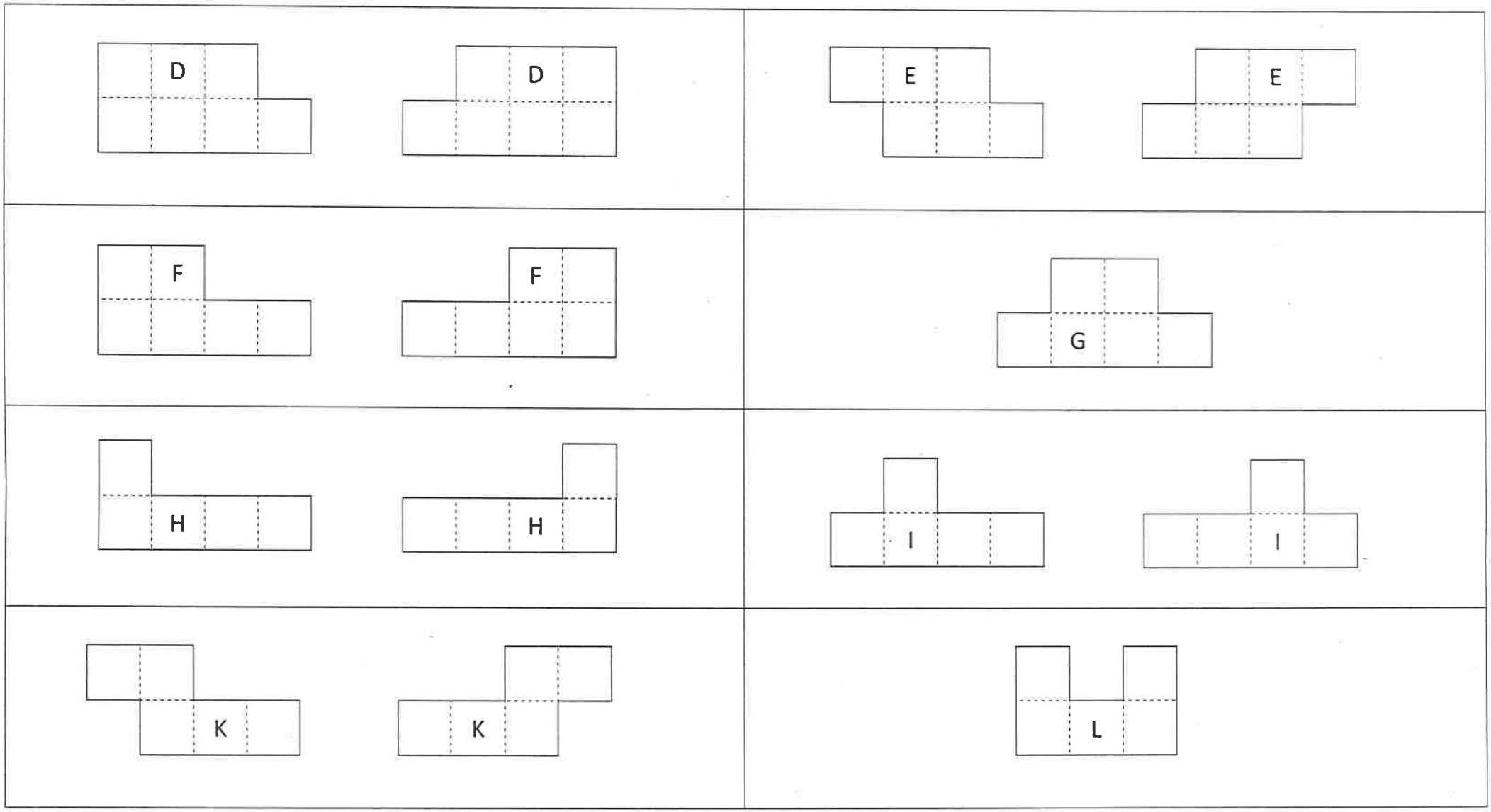

3,4 號錦囊

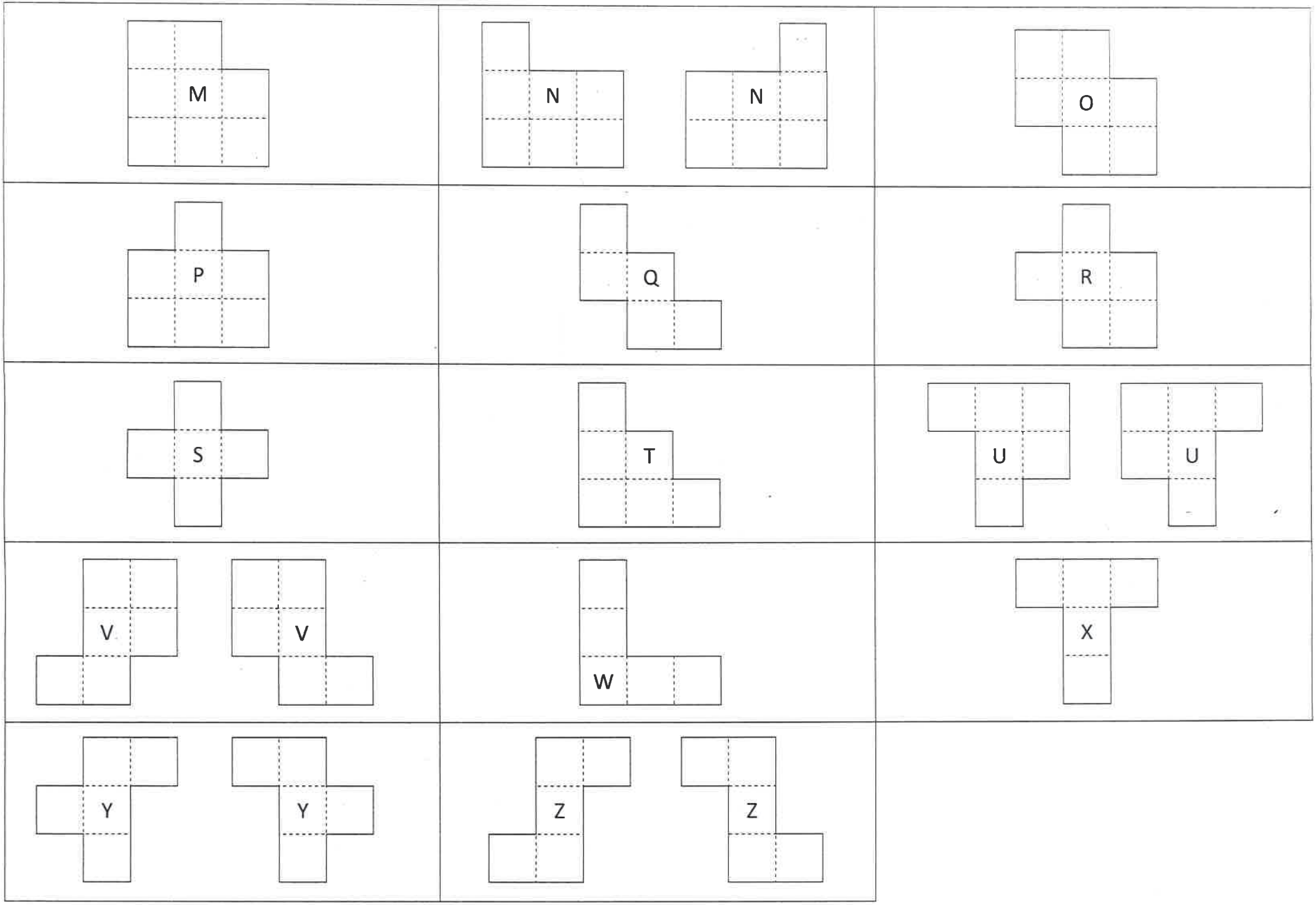